MALAPPURAM SAHODAYA APTITUDE TEST
EXAMINATION 2016-17

Class: LKG **Date:** **Marks : 60**

Reg. No. ☐ ☐ ☐ ☐ ☐ ☐ **Time : 2 Hrs**

General Instructions:

1. Candidate will be supplied with separate Question Paper and Answer Sheet.
2. Answer the questions in the OMR sheet by shading the appropriate bubble.
3. Shade the bubbles with black ball pen/HB pencil.
4. Each question carries one mark.
5. For each question below, four options are given. One of them is correct answer. Make your choice and shade the correct box.

I. Identify the animal 5 ☐

(i) 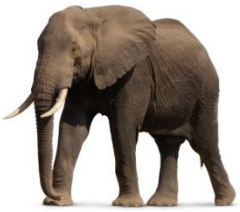

(ii) 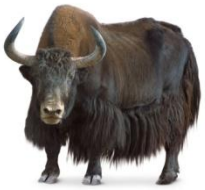

(iii) 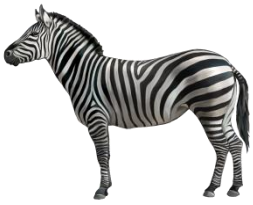

(iv) 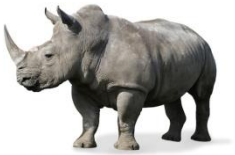

(v) 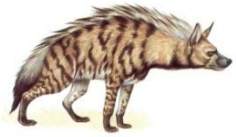

(vi) Among these, which animal is having a horn? 1 ☐

(vii) 'The animal in picture (i) is a flesh-eating animal'. Say whether this statement is true or false. 1 ☐

(viii) Name the flesh eating animal among these 1 ☐

II. Circle the picture in each row which is more than the given number. 1 ☐

(i)	8	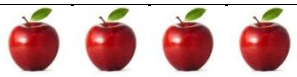	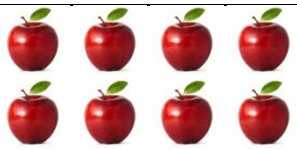	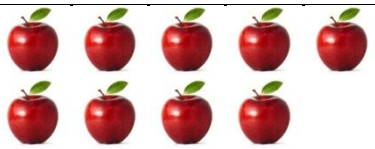
(ii)	9	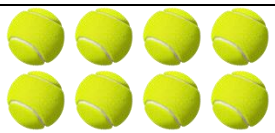	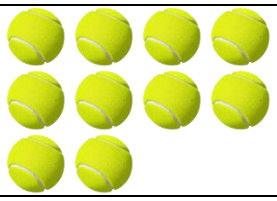	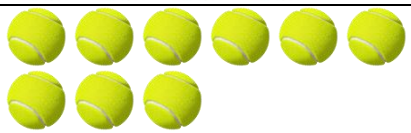

b) Now, circle the picture that is one less than the given number. 2 ☐

(i)	12			
(ii)	10			

III. Say any two:-

(i) Roots we eat 2 ☐

(ii) Leaves we eat 2 ☐

(iii) Fruits we eat 2 ☐

IV. Say any three animals that live:-

(a) On trees ? ? ? 3 ☐

(b) In water ? ? ? 3 ☐

(c) Both in land and water ? ? ? 3 ☐

V. Say any four:-

(1) Eatable / food products from milk 4 ☐

(2) Parts of our body 4 ☐

(3) Words starting with the letter **'i'** 4 ☐

VI. (i) Arrange these numbers from smallest to the greatest. 2 ☐

39 41 12 89 74 66 3 99 2

(ii) Which numbers among these is: 1

(a) The smallest? …….

(b) The greatest ? ……..

VII. Now, observe the picture of a railway station carefully. Can you say, who are they and what are they? 6

Pictures of Railway station

1) 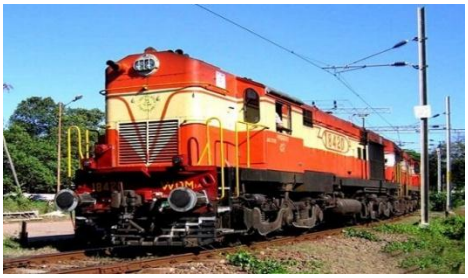

2) 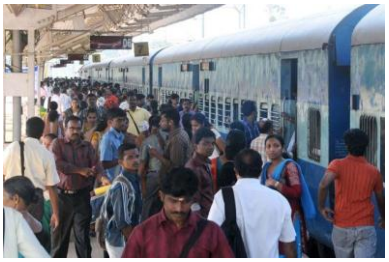

3) 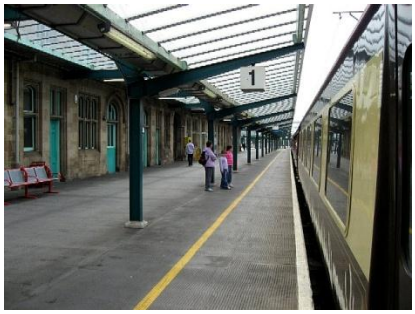

4) 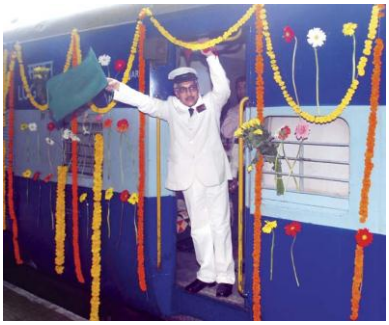

5) 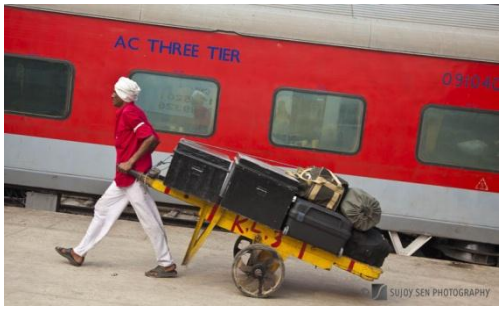

6) 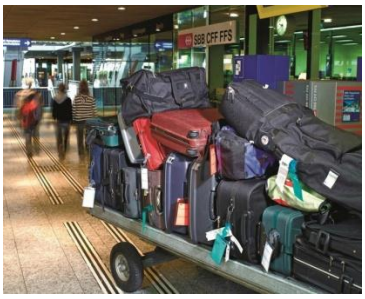

VIII. Neena got shifted to her new house.
See, her furniture is kept outside her house.
She is confused to keep which furniture where.
Can you help her?

(i) First name the items 8

(ii) Now, put the letters on them into the respective rooms. 4

a) 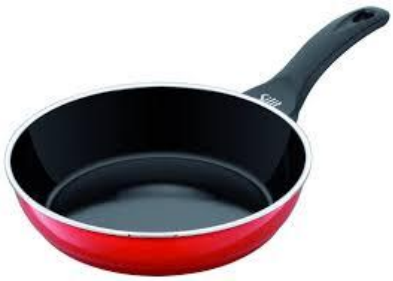

b) 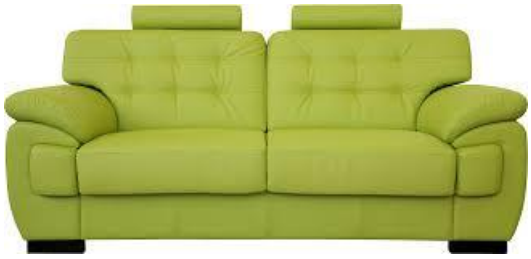

c) 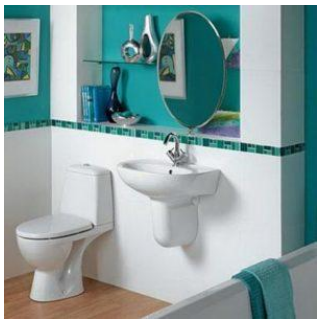

d) 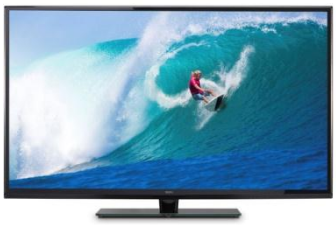

e) 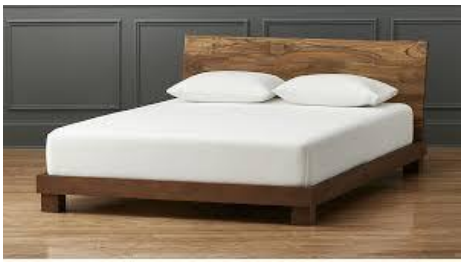

f) 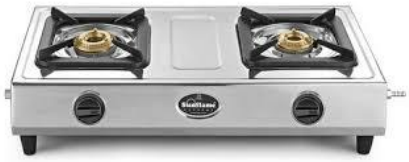

g) 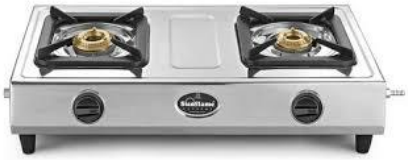

h) 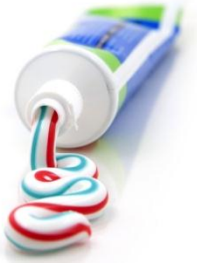

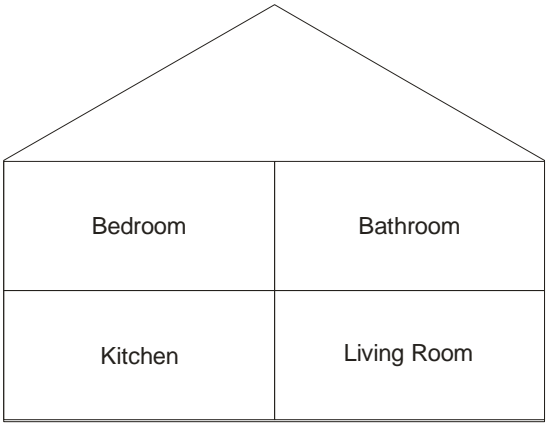