MALAPPURAM SAHODAYA APTITUDE TEST
EXAMINATION 2016-17

Class: UKG **Date:** **Marks : 60**

Reg. No. ☐ ☐ ☐ ☐ ☐ ☐ **Time : 2 Hrs**

General Instructions:

1. Candidate will be supplied with separate Question Paper and Answer Sheet.
2. Answer the questions in the OMR sheet by shading the appropriate bubble.
3. Shade the bubbles with black ball pen/HB pencil.
4. Each question carries one mark.
5. For each question below, four options are given. One of them is correct answer. Make your choice and shade the correct box.

I. Identify the pictures and write their names . 6 ☐

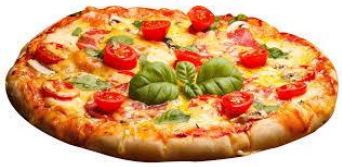

a) _____

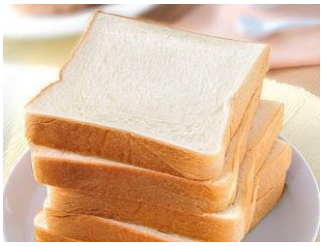

b) _____

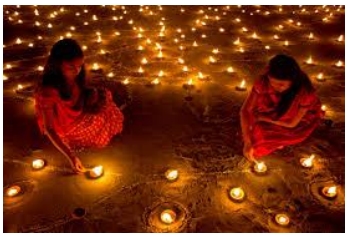

c) _____

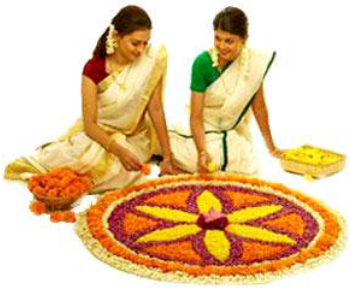

d) _____

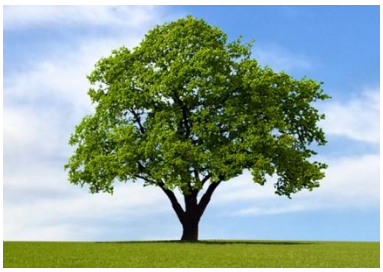

e) _____

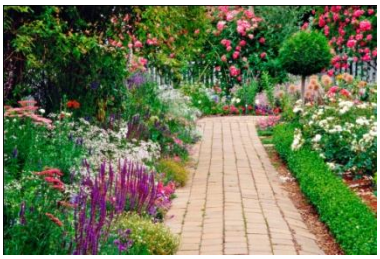

f) _____

II. Identify and make a tick mark on the correct shape 6 ☐

Circle	▭ ★ △ ○
Star	★ ▭ ○ △
Triangle	▭ △ □ ○
Oval	♡ ★ ⬭ ○
Rectangle	△ □ ○ ▭
Square	▯ ▷ □ ▭

III. I can!
Fill I n the blanks with what you can do. The word box will help you 5 ☐

Smell	Taste	Hear	Feel	See

(i) I can……. Songs

(ii) I can ……. Pickle

(iii) I can …… jasmine

(iv) I can …… hot milk

(v) I can …… that mountain

IV. Count the squares to find the answer.

a) 4 + 3 = …… 3 ☐

□ □ □ □ □ □ □

b) 8 + 4 = ……..

□ □ □ □ □ □ □ □

□ □ □ □

c)

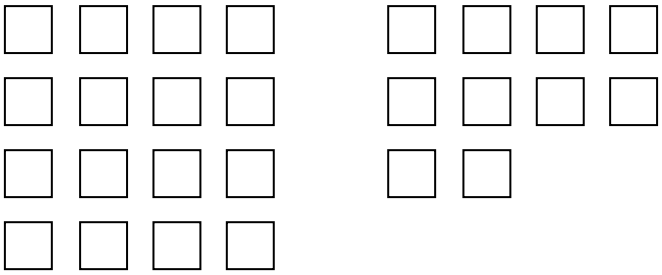

18 + 8 = ……..

V. Connect the opposite words by drawing lines from top to bottom. 10

(i)

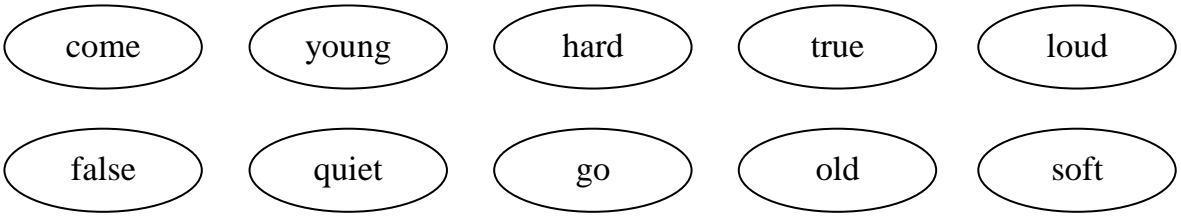

(ii)

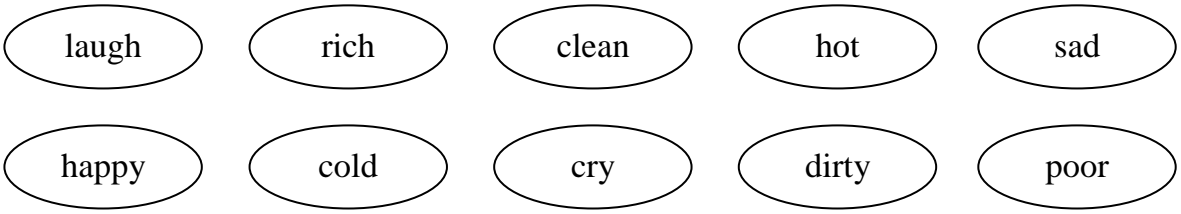

VI. Complete the box with number names and numbers 3

29	_____
18	_____
40	_____
_____	Sixty six
_____	Fifty four
32	_____

VII. a) Weeks and Months are given in the box. Underline the 'Days' Circle the 'months' 4

October	Wednesday	January	Sunday
Friday	April	March	Monday

b) Now, can you answer these questions? 6

(i) Now it is the month of …….

(ii) If today is Friday, what day is tomorrow?

(iii) What day comes before Monday?

(iv) There are …….. months in a year

(v) The last month in the year is……

(vi) Month between May and July is…….

VIII. Fill in by using the words from the box. 9

An	a	those are	
The	her	this is	and
That is	your	my	

(i)

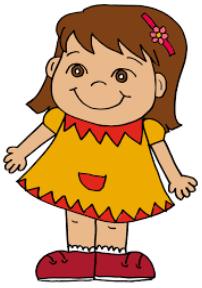

_____ A girl

_____ Name is Lucy

Leo _____ Paul are her brothers

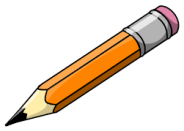

(ii)

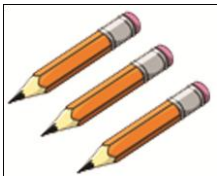

_____ a pencil

Is this _____ pencil

(iii)

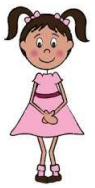

_____ pencils

(iv) I _____ Daisy

This is _____ 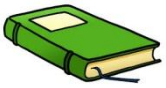 book

I also have _____ 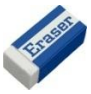

eraser with me

IX. Circle the smallest number 2 ☐

(a) 5 9 3 12

(b) 99 49 89 29

X. Look at the picture and fill in the blanks to complete the words 6 ☐

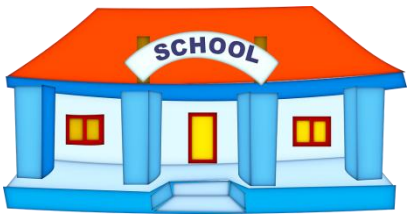

a) …….. C …….. O …… …….

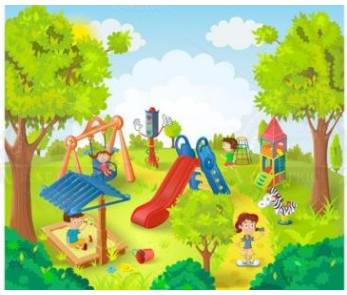

b) ……. A ……. K

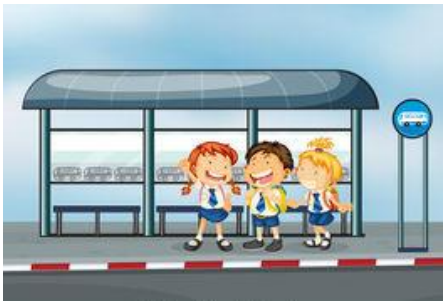

c) ……..U…..S……O……..

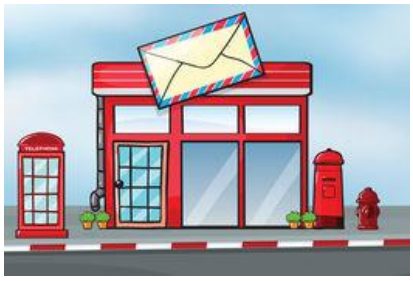

d)

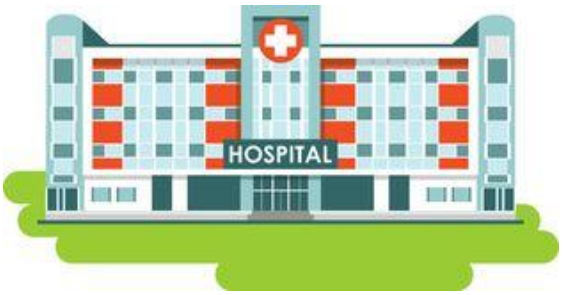

P……. …..T …….FFI……E

d)

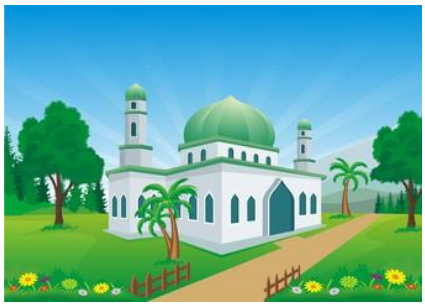

…… OS ….. …… T …… L

f) …… …… SQ …… ……